Name: _____ Datum: _____

Schreibe die Anzahl in die Kästchen. 0 1 2 3 4 5 6 **ZR 0–6**

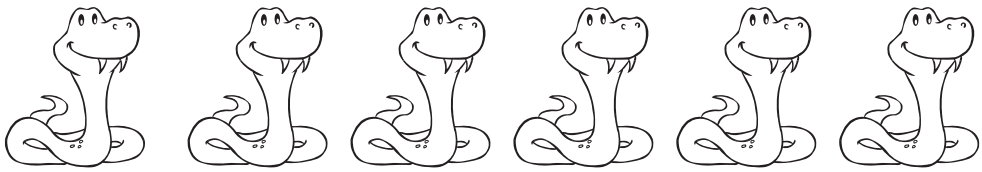	
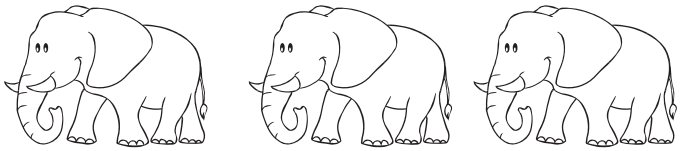	
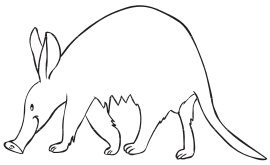	
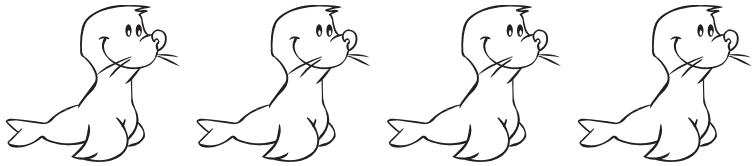	
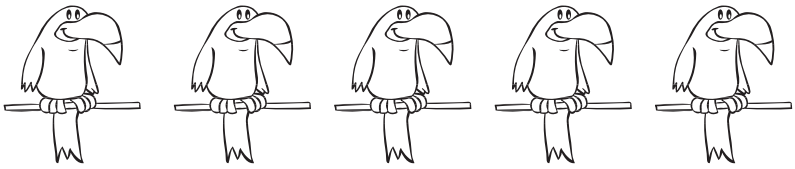	
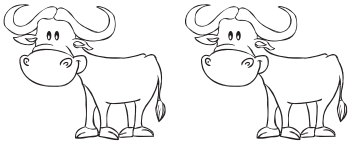	
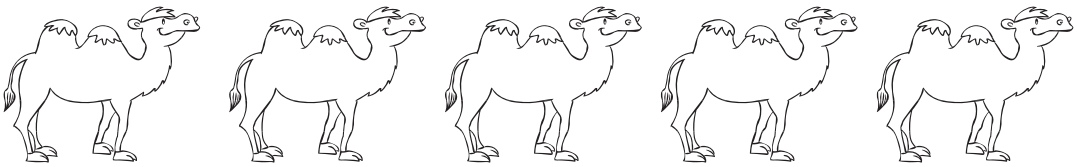	
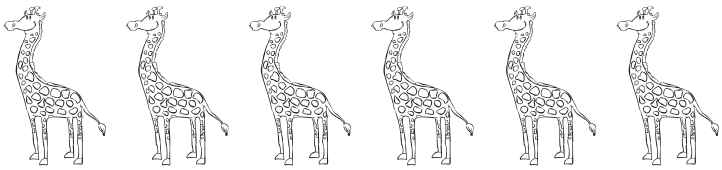	
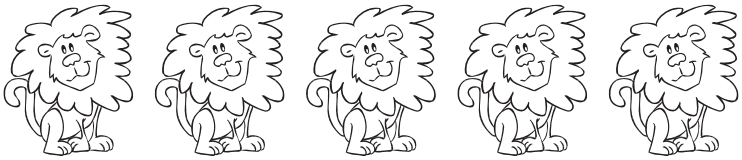	

© Persen Verlag

Name: _____ Datum: _____

Schreibe die Anzahl in die Kästchen. 0 1 2 3 4 5 6 **ZR 0–6**

●●●●● ●○○○○	
●●●○○ ○○○○○	
●●●●○ ○○○○○	
●●○○○ ○○○○○	
●○○○○ ○○○○○	
○○○○○ ○○○○○	
●●●●○ ○○○○○	
●●●●● ●○○○○	
●●●●● ○○○○○	

© Persen Verlag

Name: _____ Datum: _____

Schreibe die Anzahl auf. 0 1 2 3 4 5 6 **ZR 0–6**

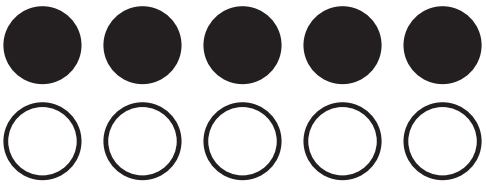

_____

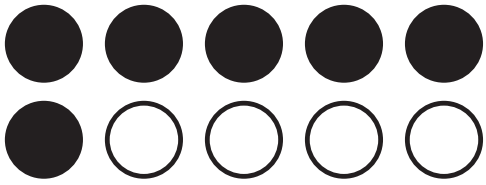

_____

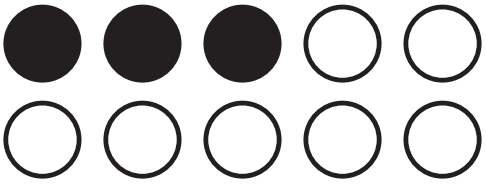

_____

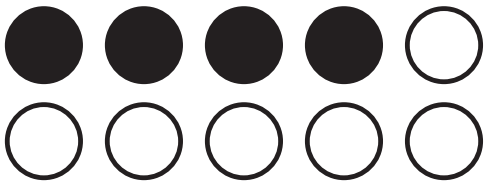

_____

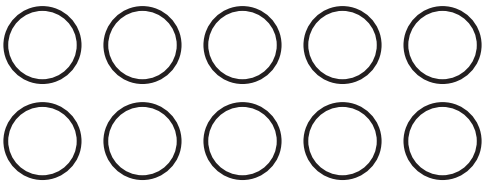

_____

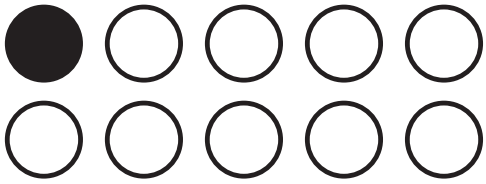

_____

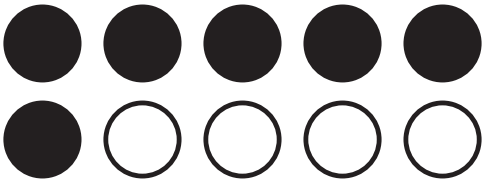

_____

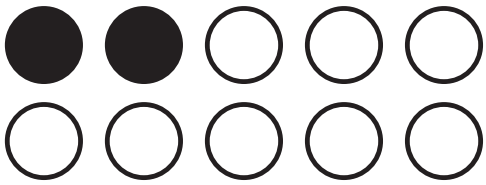

_____

© Persen Verlag

Name: _____ Datum: _____

Wie viele Perlen sind auf der Schnur? 0 1 2 3 4 5 6 ZR 0–6

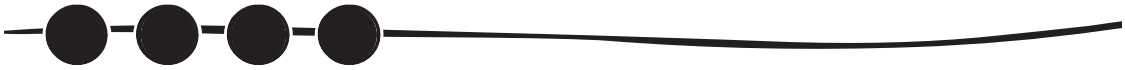	
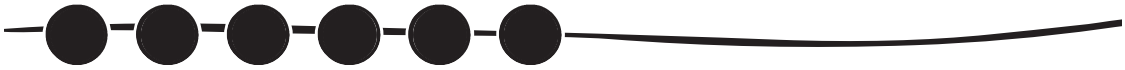	
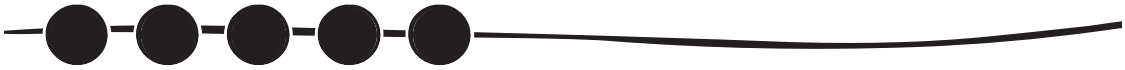	
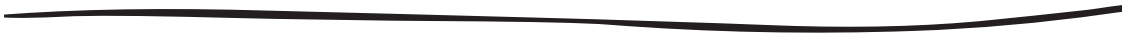	
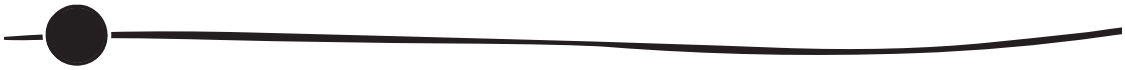	
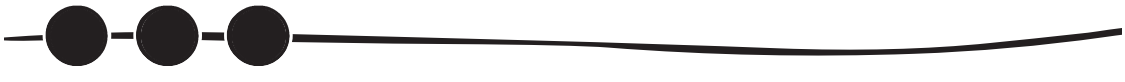	
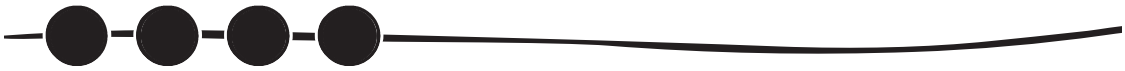	
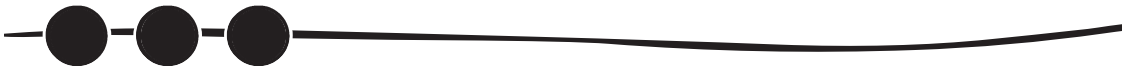	
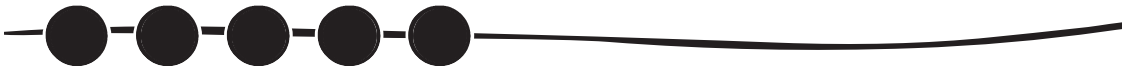	
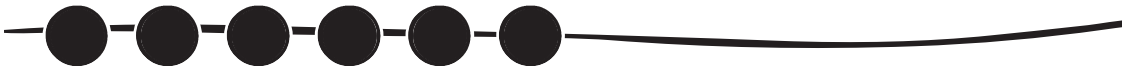	
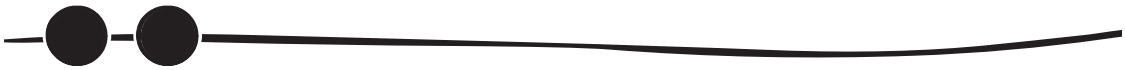	

© Persen Verlag

Name: _____ Datum: _____

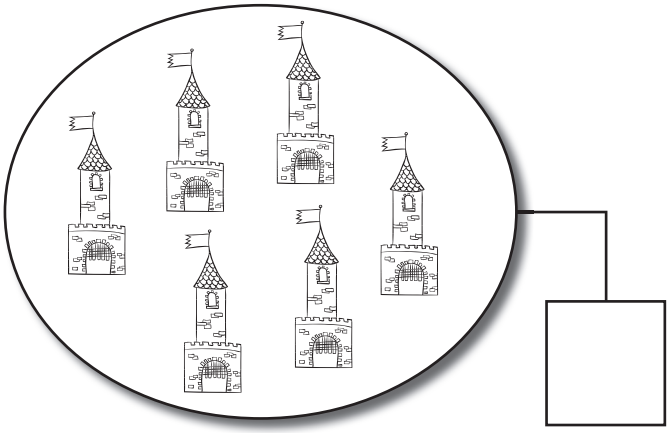

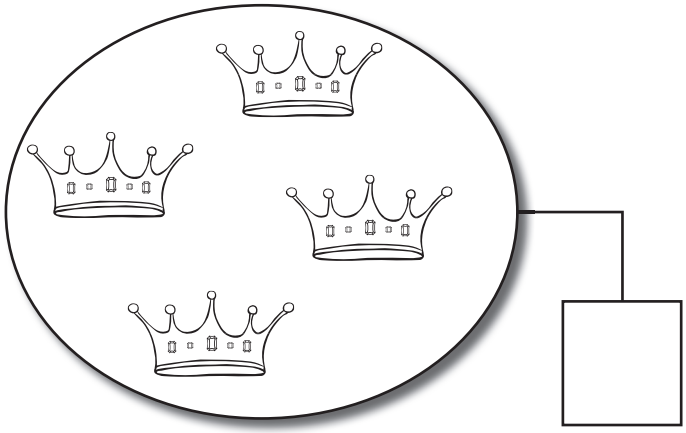

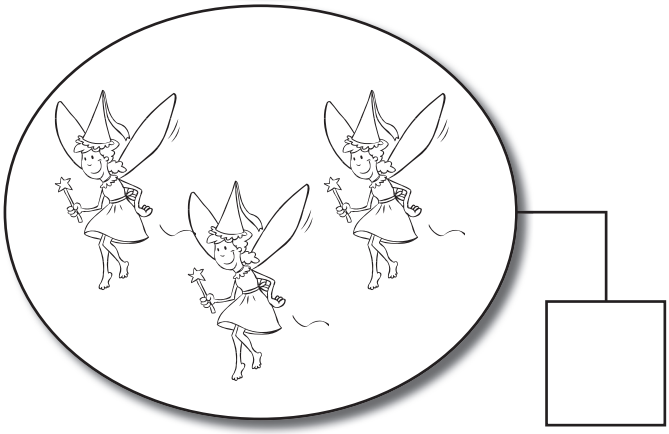

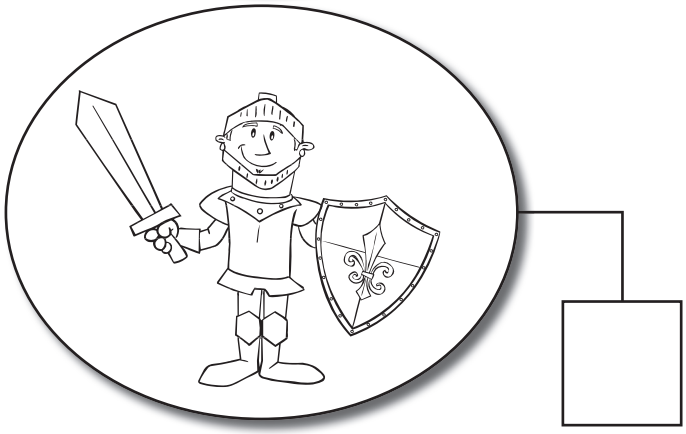

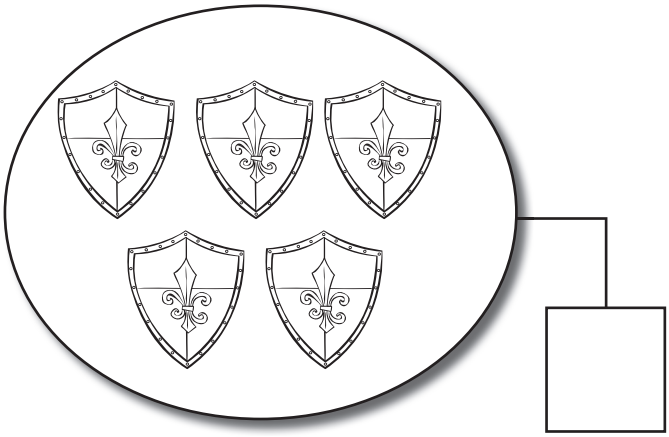

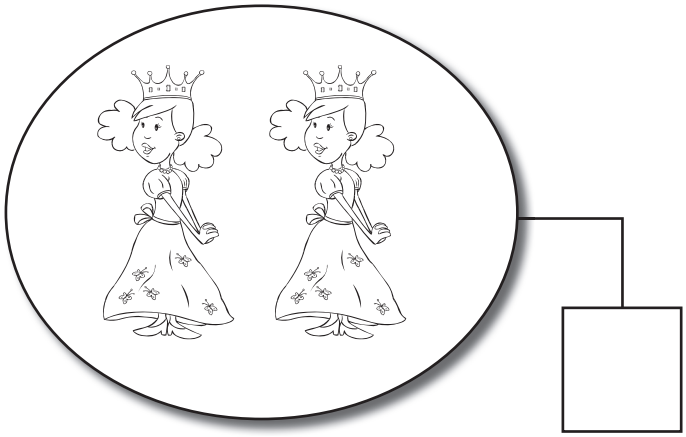

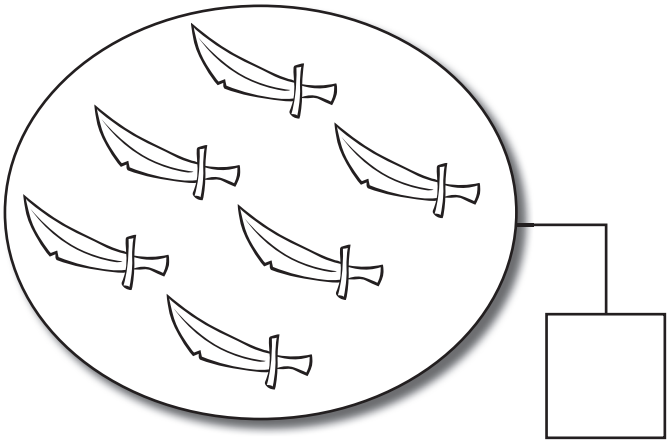

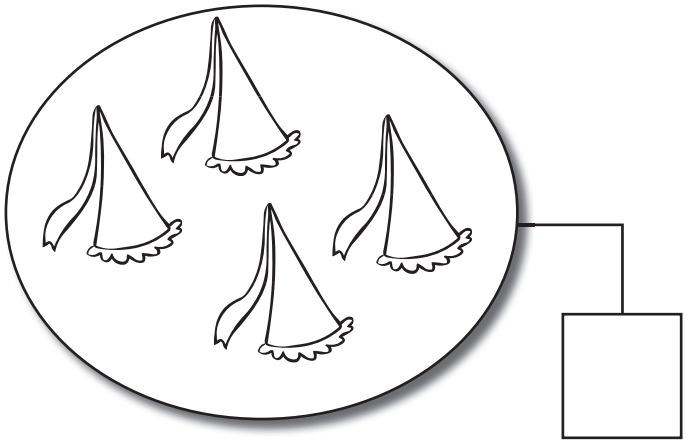

Schreibe die Anzahl in die Kästchen. 0 1 2 3 4 5 6 **ZR 0–6**

© Persen Verlag

Name: _____ Datum: _____

Male die Anzahl aus. **ZR 0–6**

	6
	3
	2
	4
	1
	5
	4
	6
	2
	5
	3

© Persen Verlag

Name: _____ Datum: _____

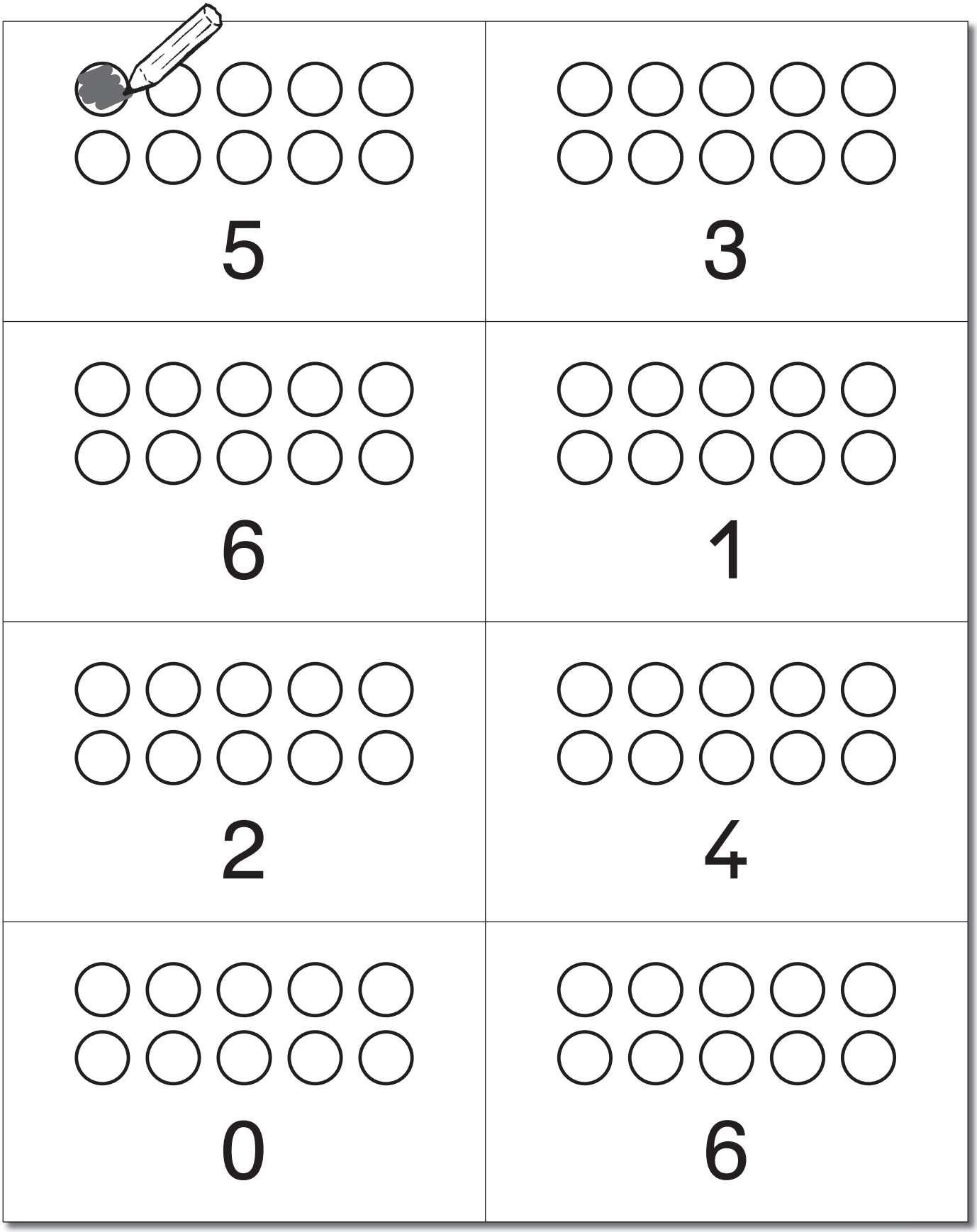

Male die Anzahl aus. **ZR 0–6**

© Persen Verlag

Name: _____ Datum: _____

Male Perlen auf die Schnur. **ZR 0–6**

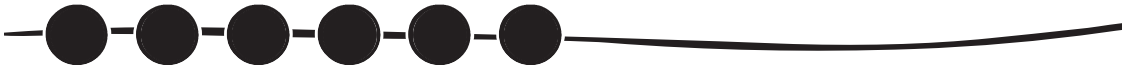	6
	4
	2
	5
	1
	3
	6
	3
	4
	0
	5

© Persen Verlag